Genius International Mathematical Olympiad

Sample Questions
Age Group 2

Which word does not belong?

A. Elephant
B. Giraffe
C. Lion
D. Banana

Which shape has four sides of equal length?

A. Square
B. Rectangle
C. Triangle
D. Circle

If all mammals have fur, and a dog is a mammal, does a dog have fur?

A. Yes, a dog has fur
B. No, a dog does not have fur

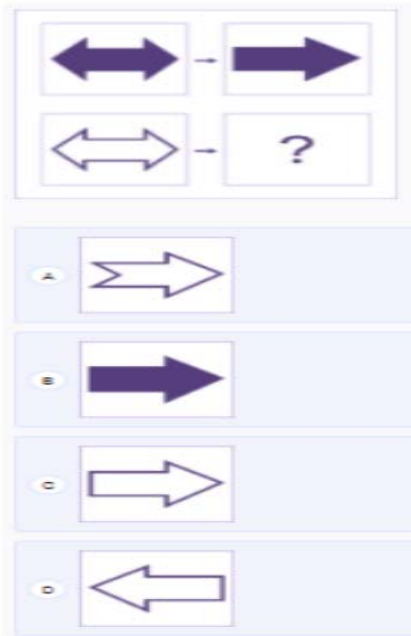

Which image completes the pattern?

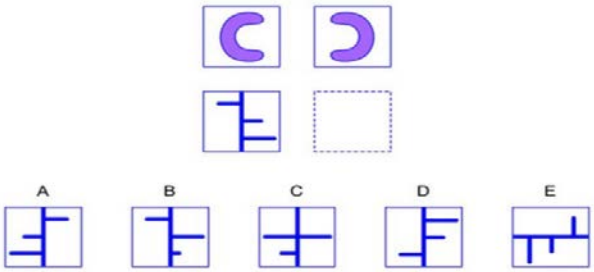

Which image completes the pattern?

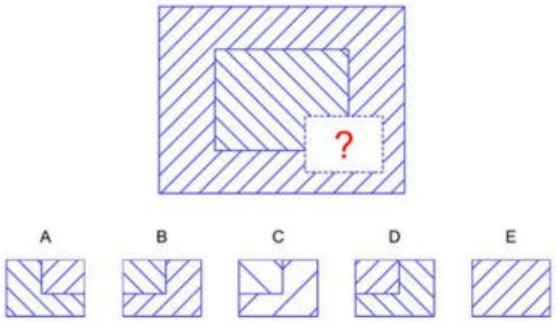

Which image completes the pattern?

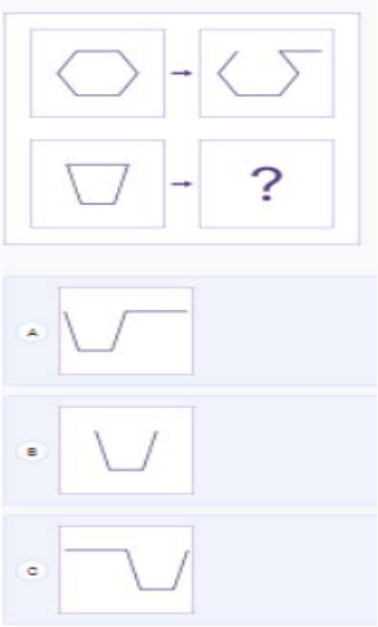

Which image completes the pattern?